# Clock Face Review

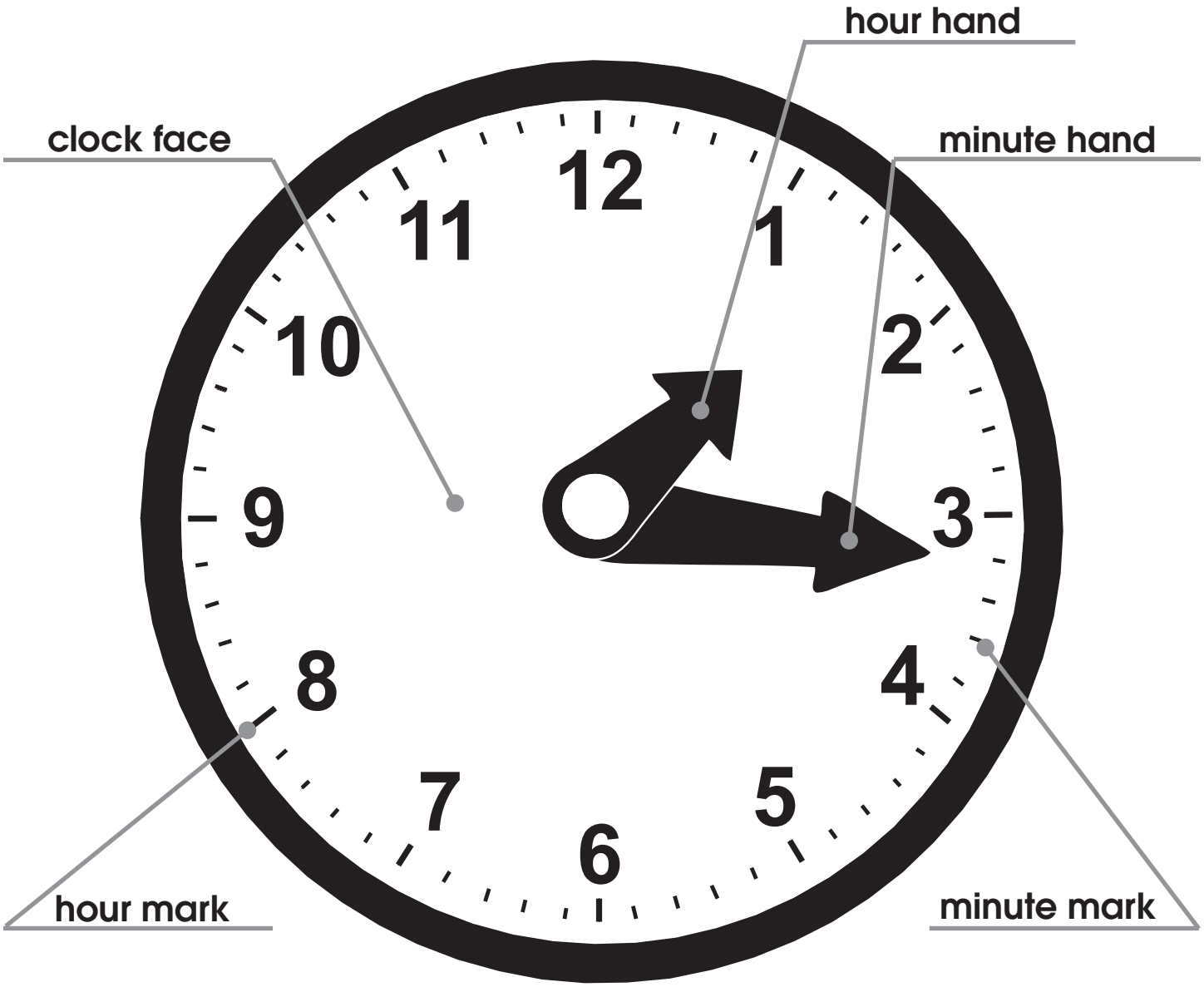


**Clock Face:**
Made up of 2 hands, 12 numbers, and 60 marks. These combine to tell the minutes and hours in a day.

**Hour Hand:**
The little hand. It tells the hour. It takes 60 minutes for the hour hand to reach the next hour mark.

**Minute Hand:**
The big hand. It tells how many minutes have passed in the hour. It takes 60 seconds for the minute hand to reach the next minute mark.

**Minute Marks:**
The small marks going around the clock. They tell what minute in the hour it is. *There are 60 minutes in an hour.*

**Hour Marks:**
The marks with the large numbers (1-12) next to them. They tell the hour. *There are 12 hours in half a day and 24 hours in a whole day.*

Name _____

# Hour

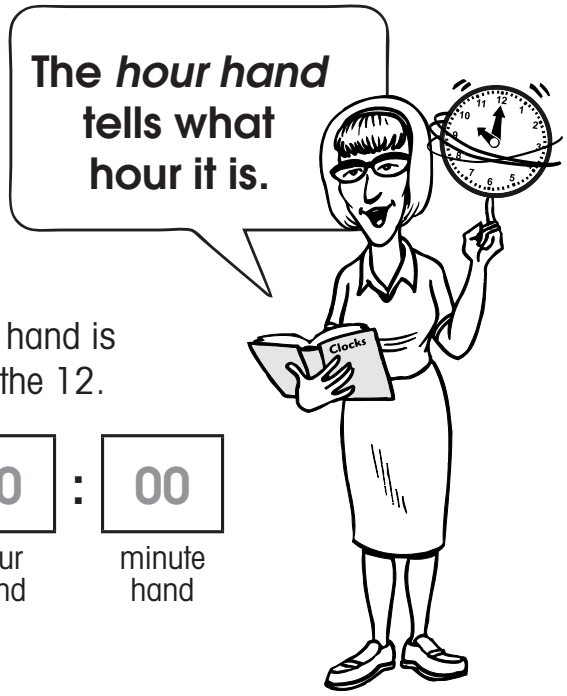

When the *minute hand* points exactly to the 12, and the *hour hand* points to a number, that is the *exact hour*.

The minute hand is pointing to the 12.

The hour hand is pointing to the 10. That is the hour.

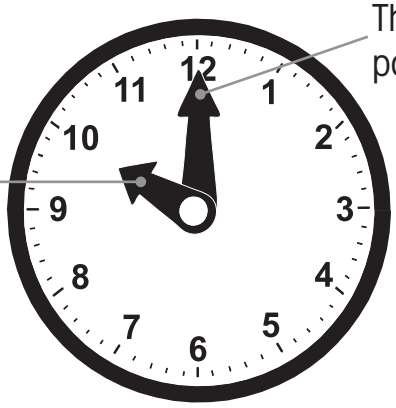

| 10 | : | 00 |
|---|---|---|
| hour hand | | minute hand |

The time above is ten o'clock.

---

**Write the time for each clock two different ways.**

1.

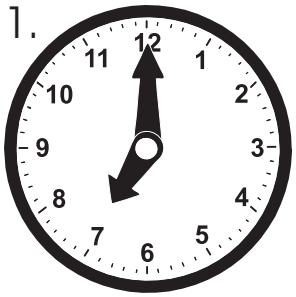

o'clock

[ ] : [ ]

2.

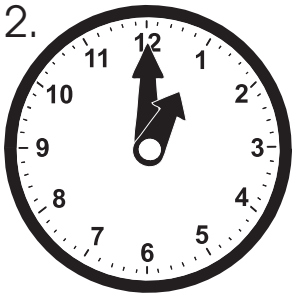

o'clock

[ ] : [ ]

3.

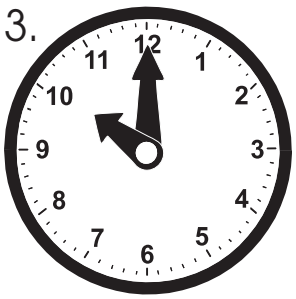

o'clock

[ ] : [ ]

4.

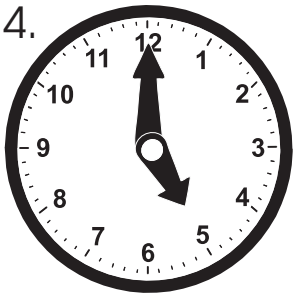

o'clock

[ ] : [ ]

5.

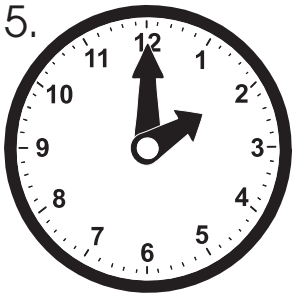

o'clock

[ ] : [ ]

6.

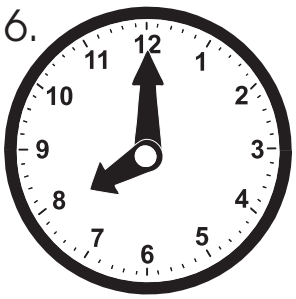

o'clock

[ ] : [ ]

Name _____

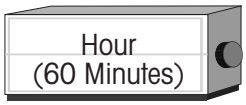


# Draw the Hands

**Draw the hands for each time shown. Use a blue crayon for the hour hand and a red crayon for the minute hand.**

1. 4:00

2. 8:00

3. 12:00

4. 1:00

Name _____

Hour, Half-Hour, Quarter-Hour

# Write the Time

## Write the time for each clock two different ways.

1. 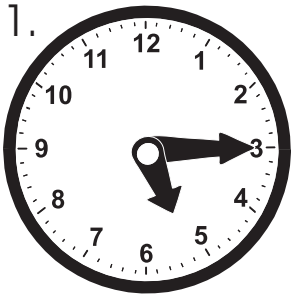

_____

☐ : ☐

2. 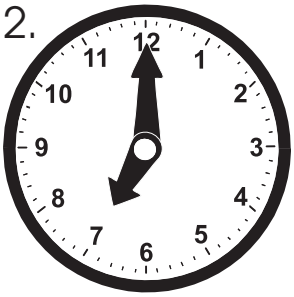

_____

☐ : ☐

3. 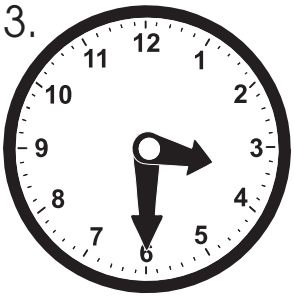

_____

☐ : ☐

4. 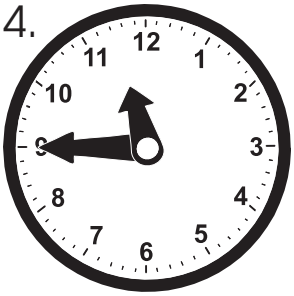

_____

☐ : ☐

5. 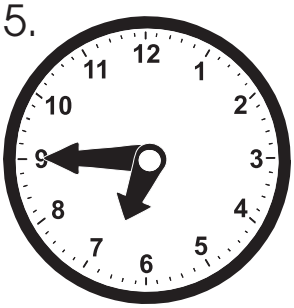

_____

☐ : ☐

6. 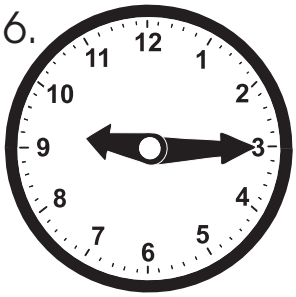

_____

☐ : ☐

7. 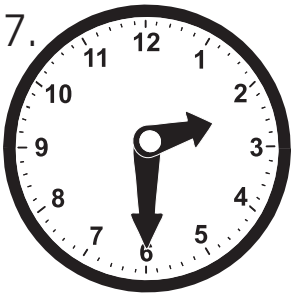

_____

☐ : ☐

8. 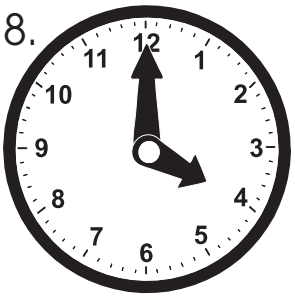

_____

☐ : ☐

9. 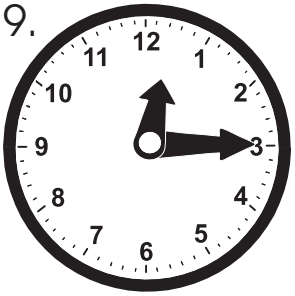

_____

☐ : ☐

10. 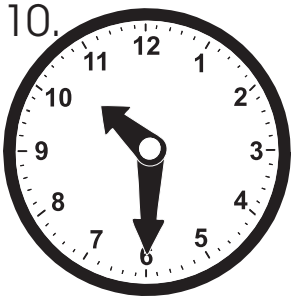

_____

☐ : ☐


©Remedia Publications

Name _____

Hour, Half-Hour, Quarter-Hour

# Grouping Balloons

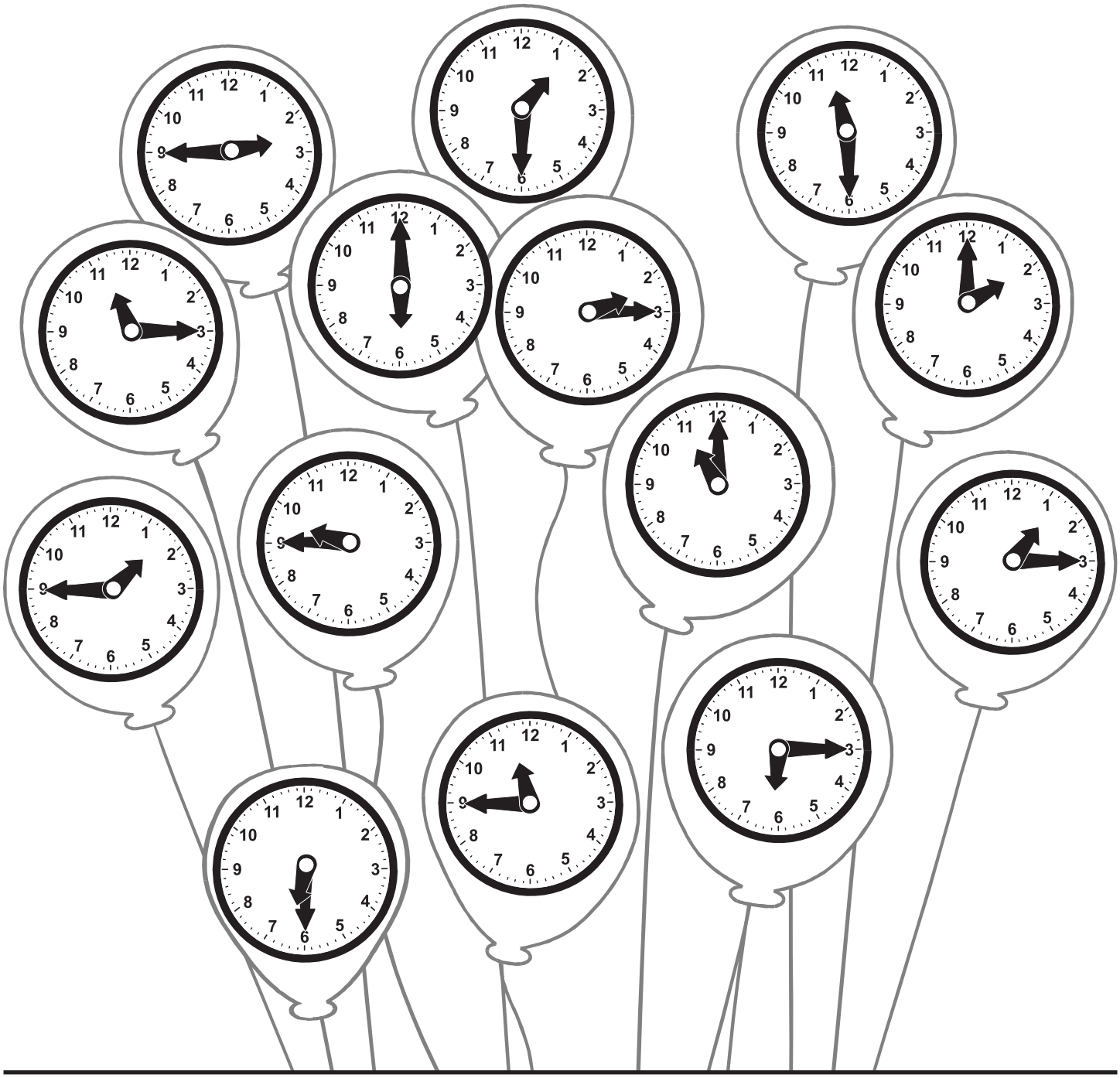

**Use the chart to color the balloons. Then write the times in the chart.**

| | Find These Times | Color | Write the Times |
|---|---|---|---|
| 1. | Hour | blue | _____ _____ _____ |
| 2. | Half-Hour | red | _____ _____ _____ |
| 3. | Fifteen Minutes | green | _____ _____ _____ _____ |
| 4. | Forty-Five Minutes | orange | _____ _____ _____ _____ |


©Remedia Publications

Name _____

Hour, Half-Hour, Quarter-Hour

# Written Times

**Read the times. Then draw the hands.**

1.

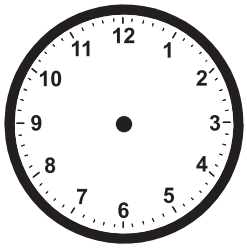

twelve o'clock

2.

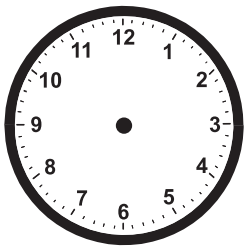

three thirty

3.

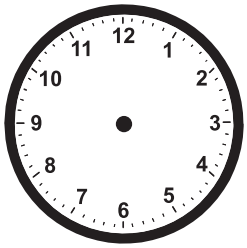

five forty-five

4.

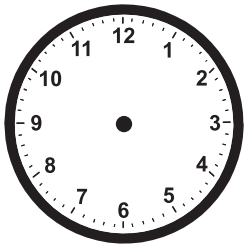

eleven fifteen

5.

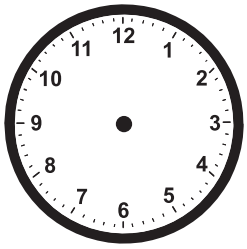

eight thirty

6.

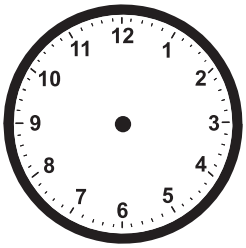

seven fifteen

7.

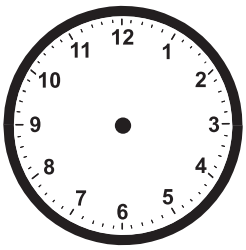

nine fifteen

8.

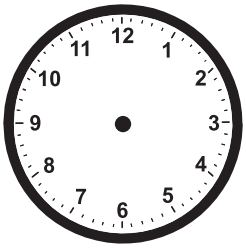

ten forty-five

9.

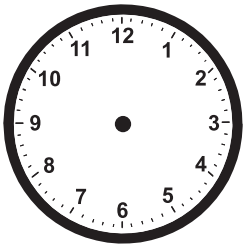

one o'clock

10.

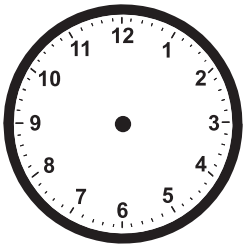

six thirty